2. Check ✓ the set that has more.

(a)

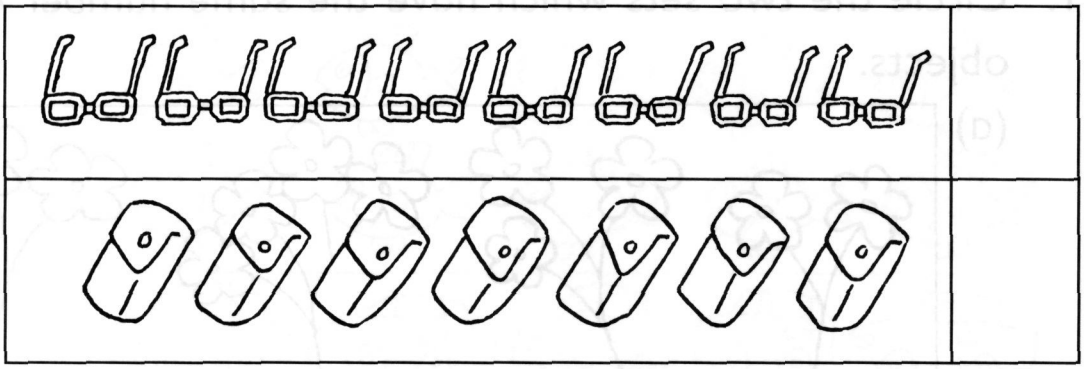

(b)

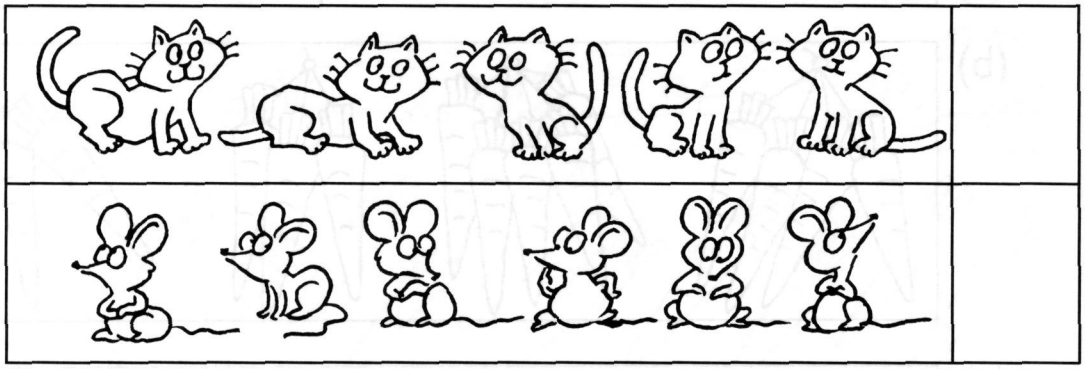

3. Check ✓ the set that has less.

(a)

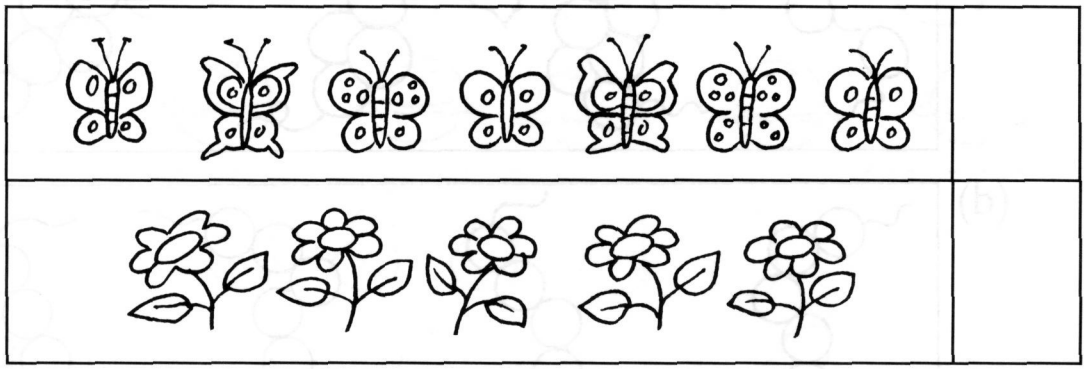

(b)

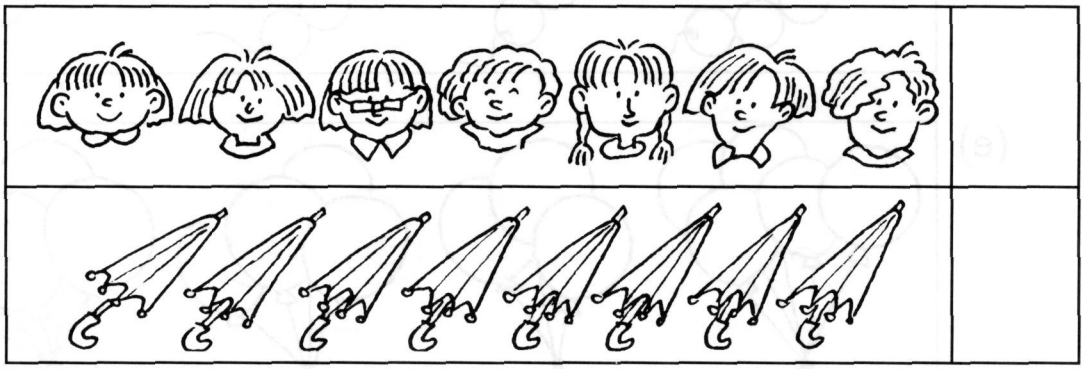